Quiz Section Test 3-AB

Answers are given in red.

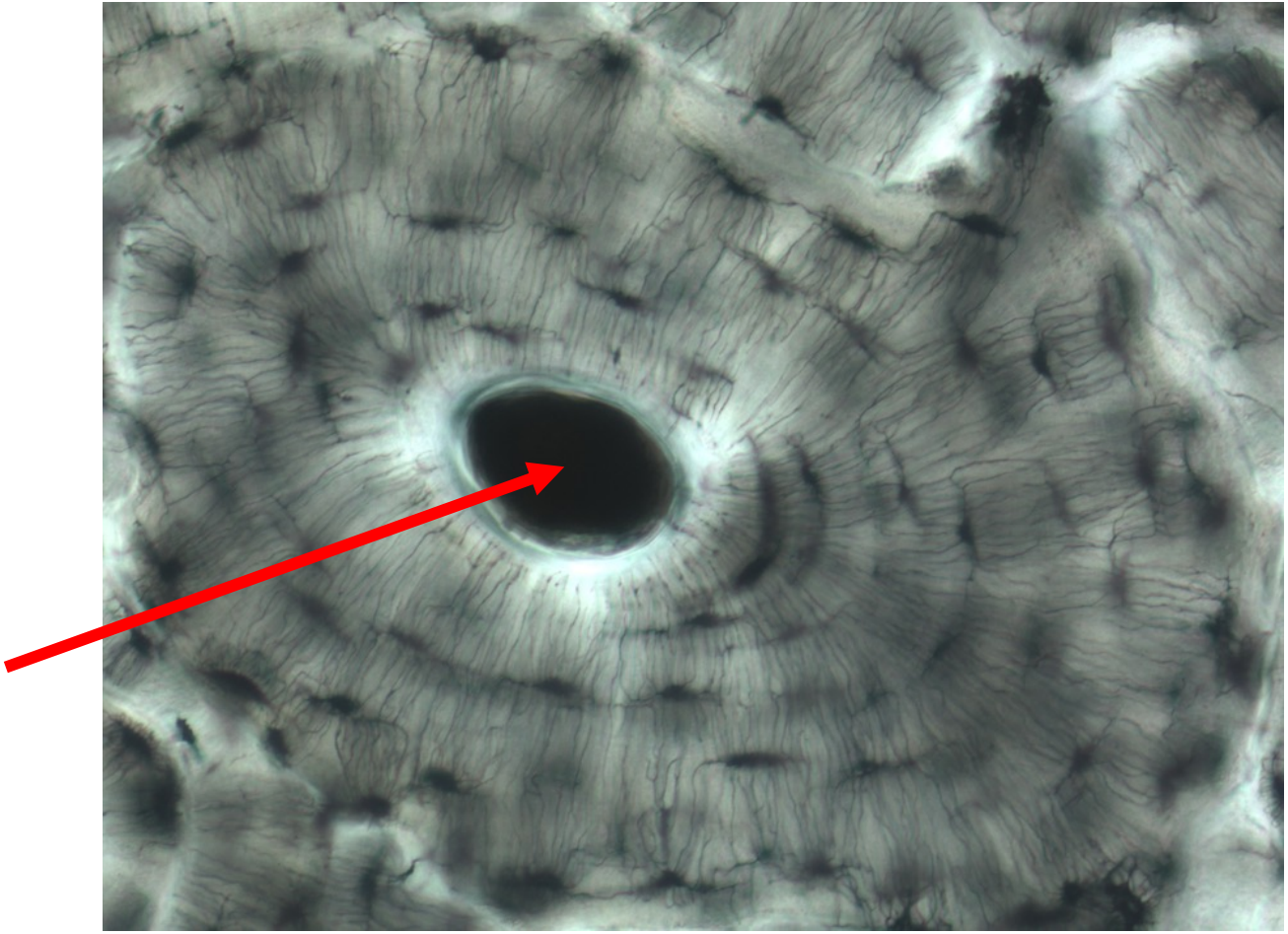

1. Which of the following is indicated by the arrow?

a. osteocyte
b. lamella
c. lacuna
d. Haversian canal
e. chondrocyte

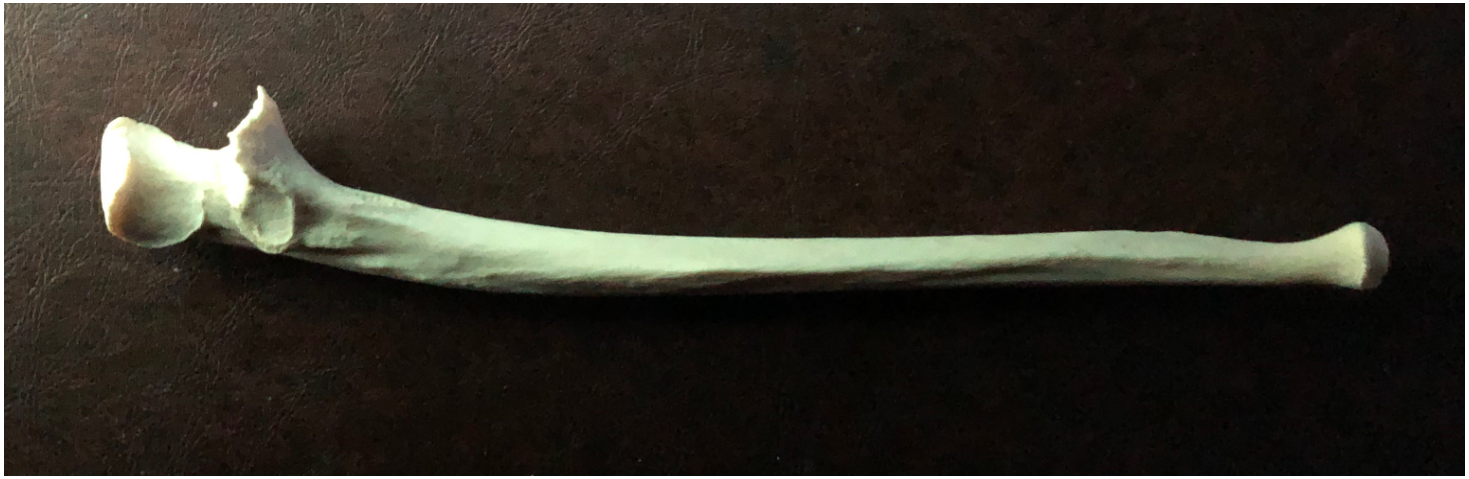

2. Name the bone shown.

ulna

lateral view

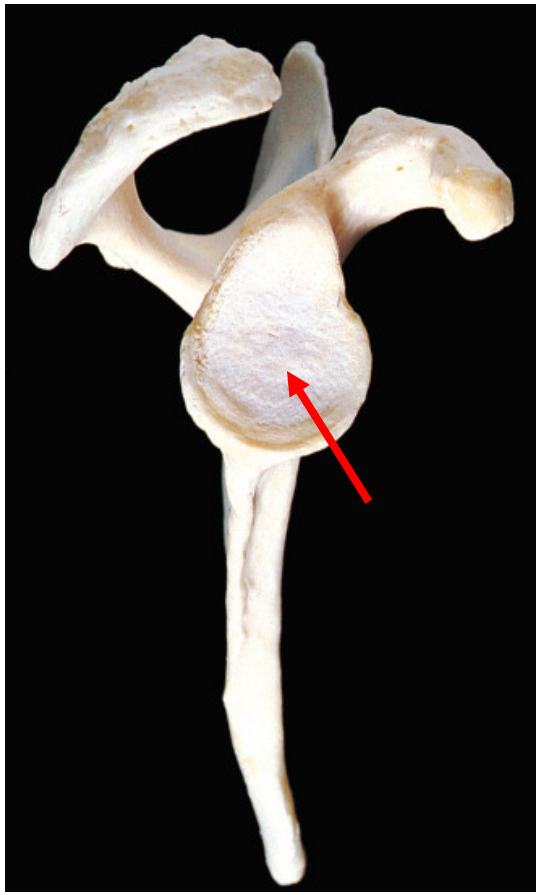

3. Name the <u>specific part of the bone</u> indicated by the arrow.

glenoid cavity

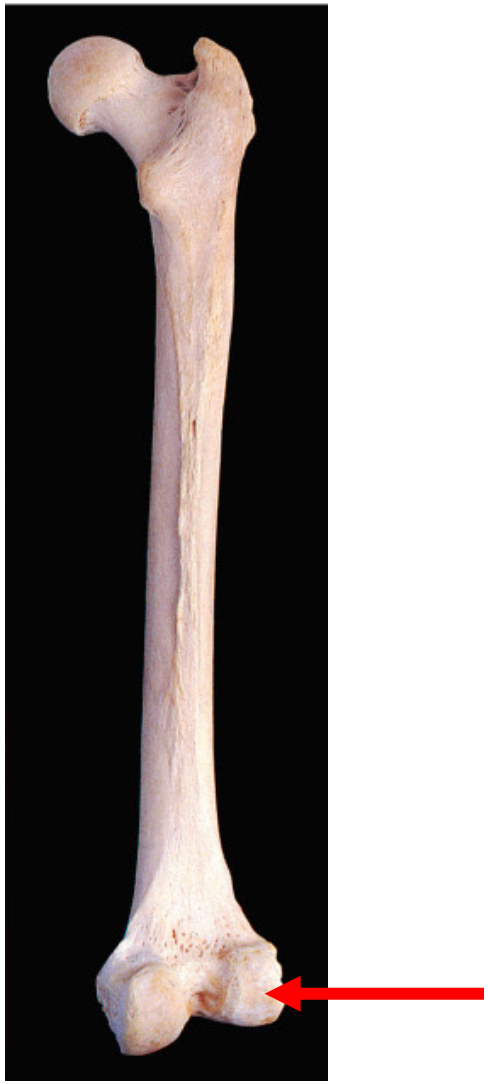

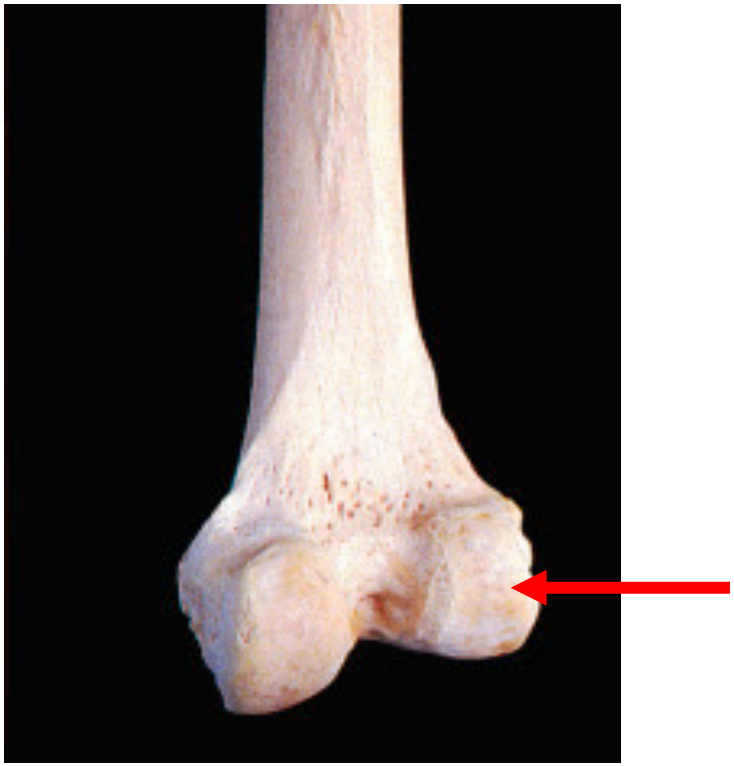

4. Name the specific part of the bone shown by the arrow.

lateral condyle

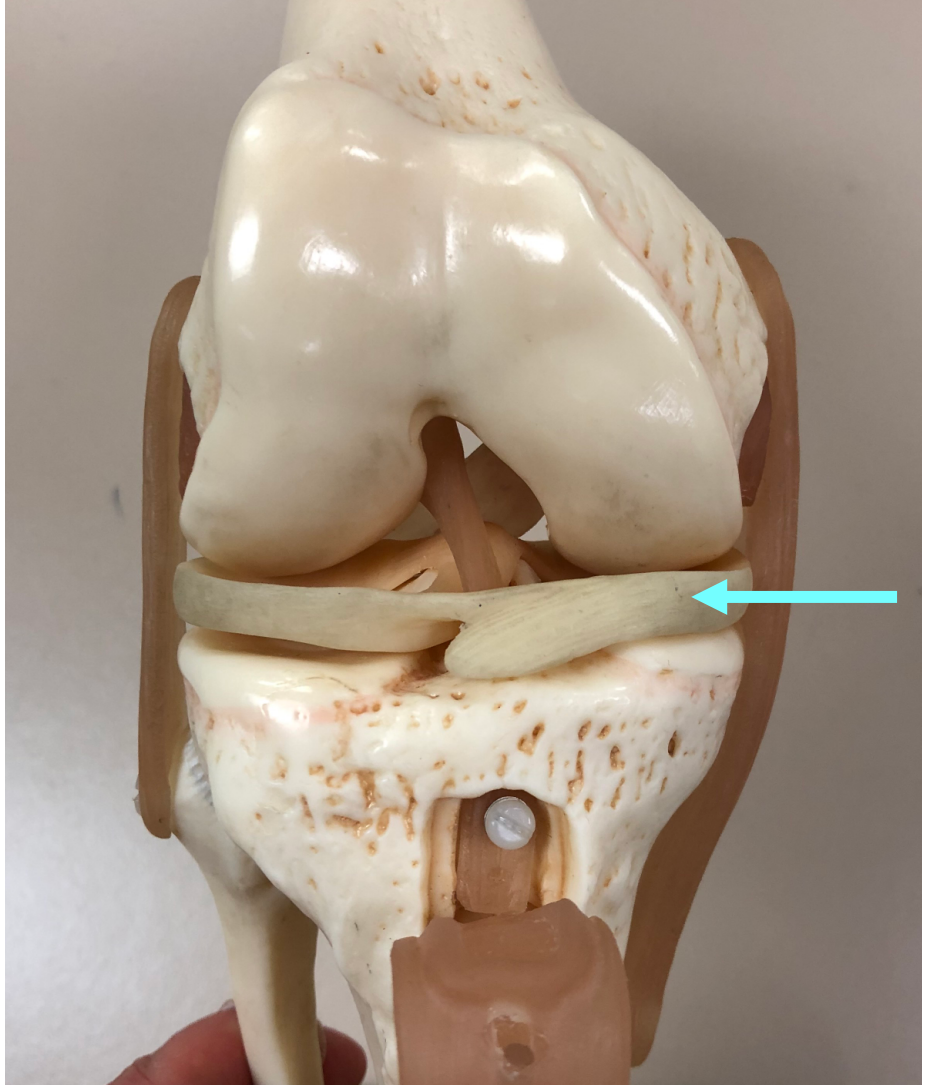

5. Name the structure indicated by the arrow.

medial meniscus