Quiz Section Test 4-AB

Answers are given in red.

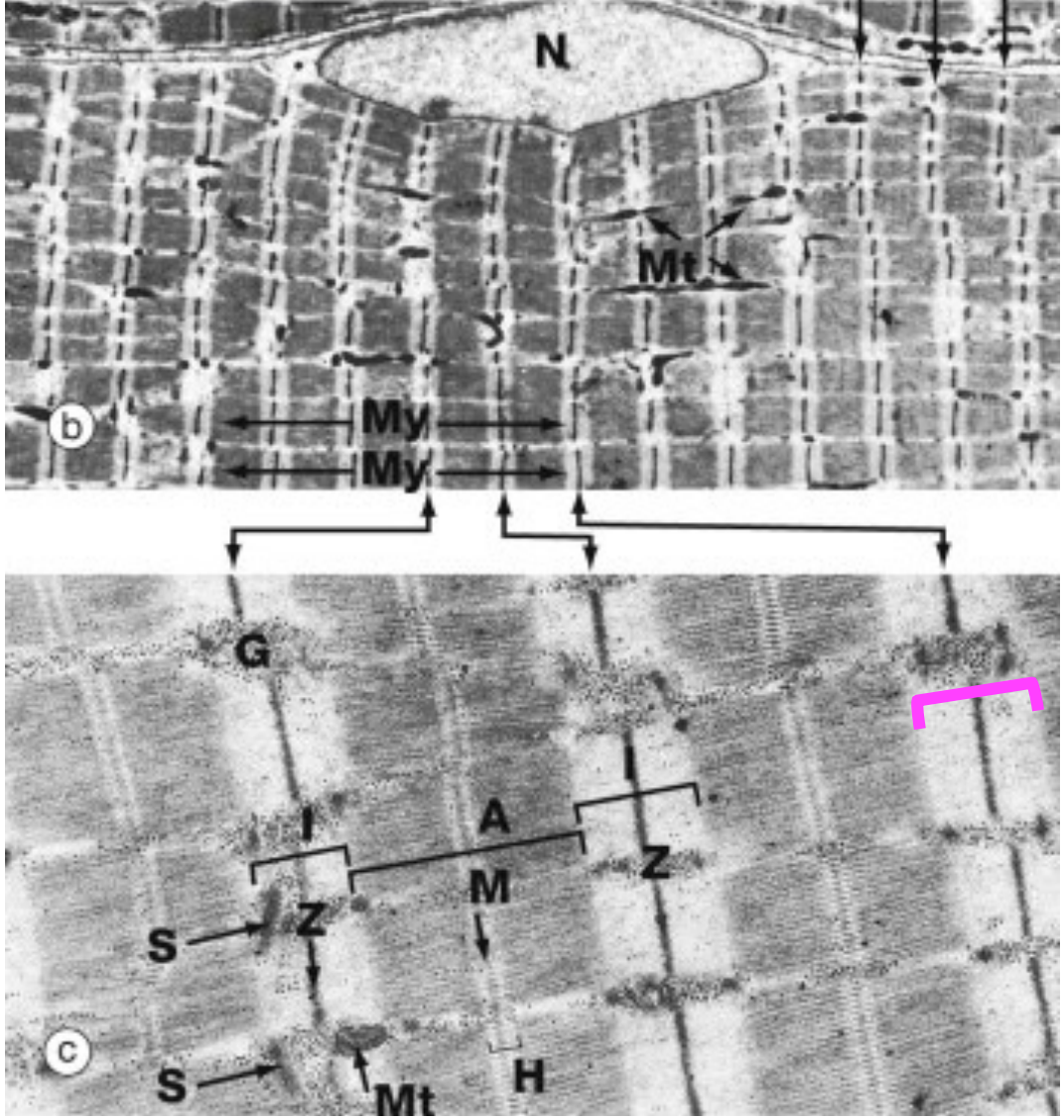

1. Name the region indicated by the pink bracket.

I-band

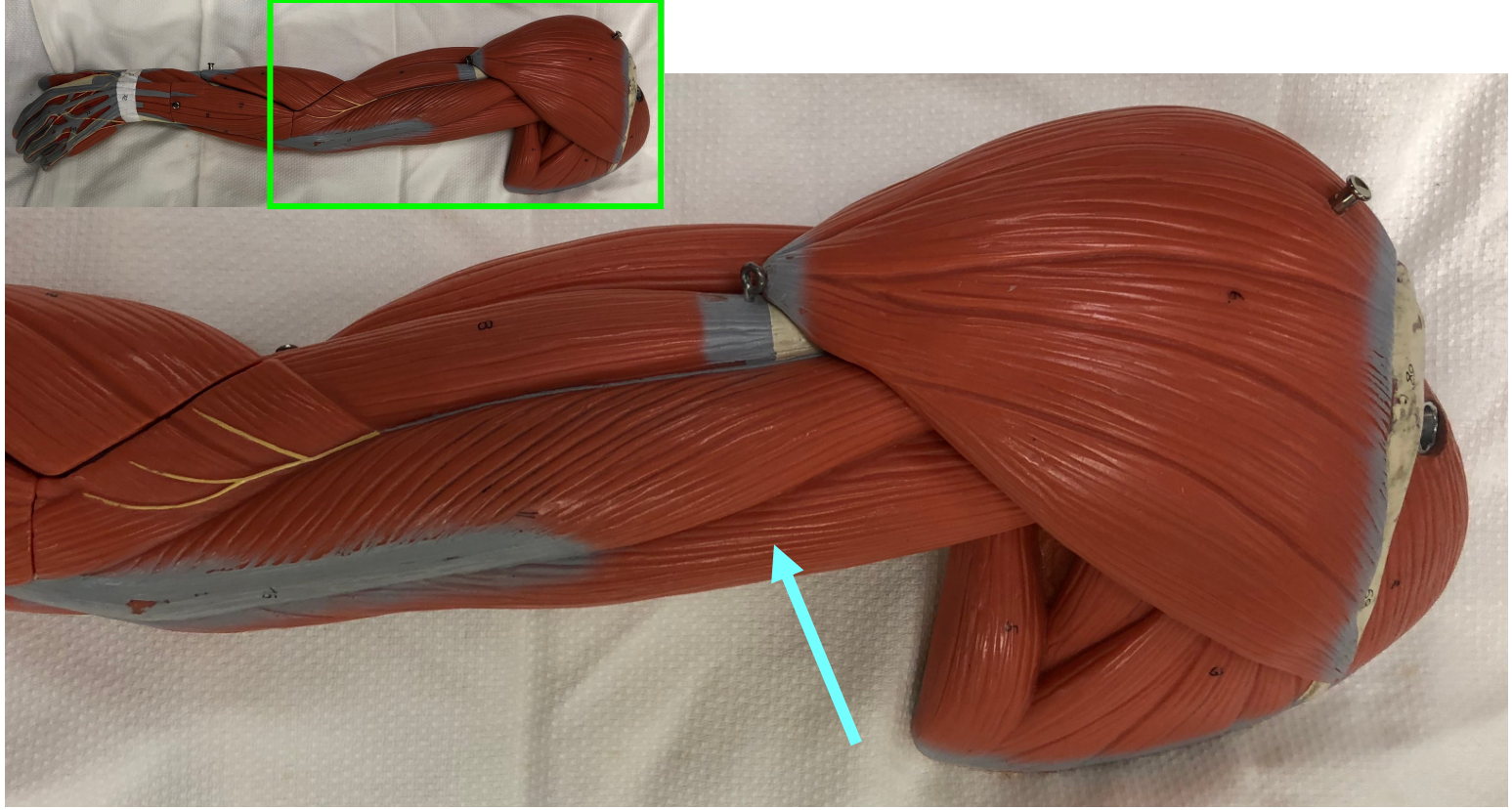

2. Name the muscle indicated by the arrow.

triceps brachii

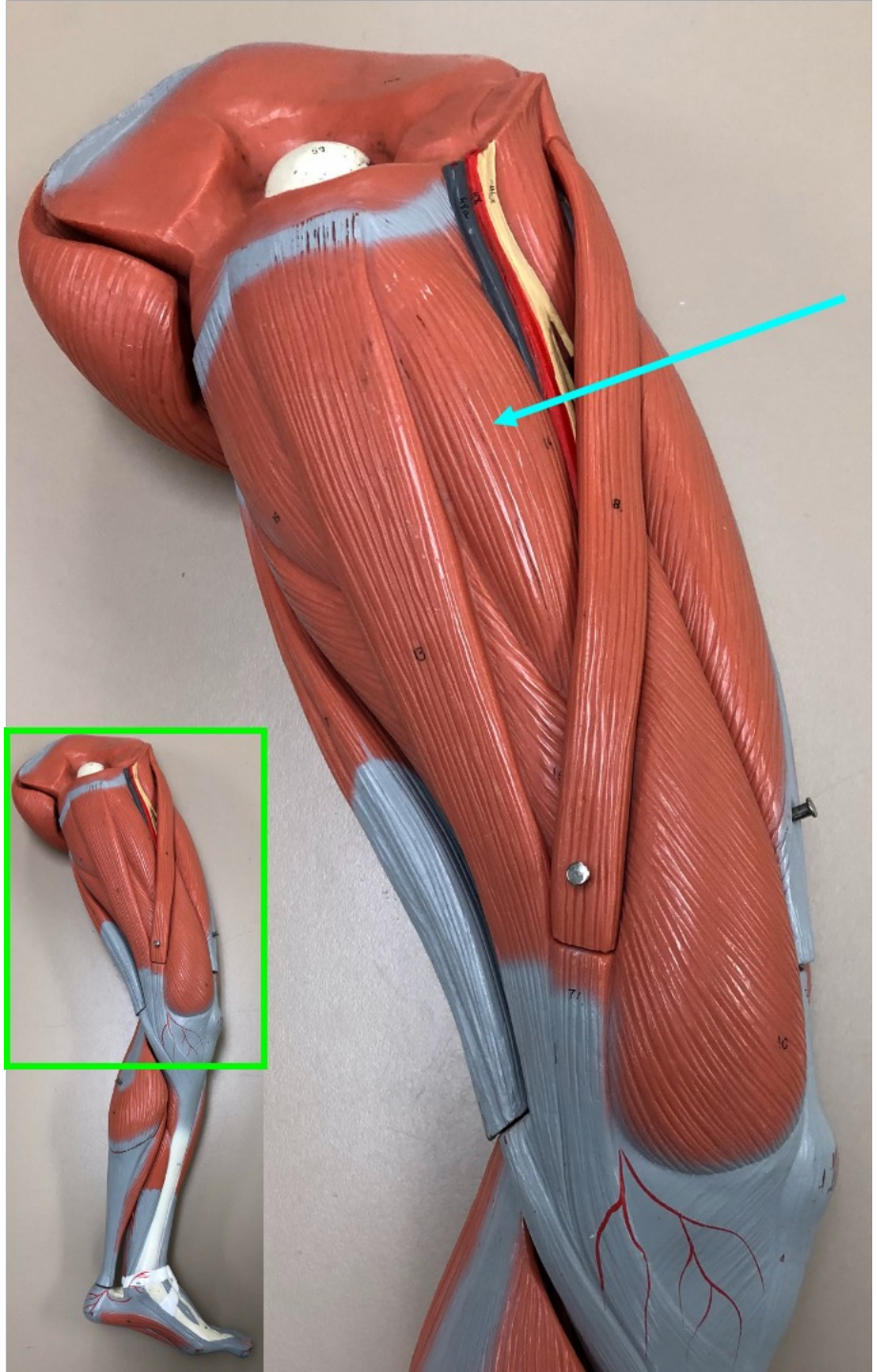

3. Name the <u>action</u> of the muscle indicated by the arrow.

adduction of the thigh

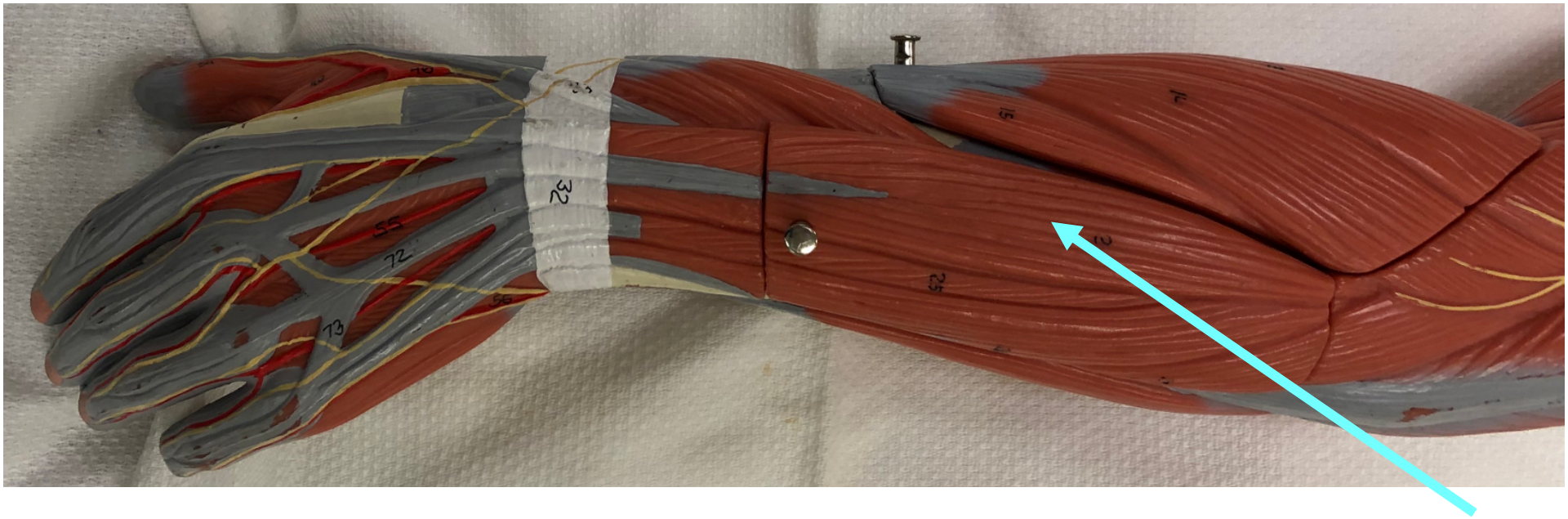

4. Which of the following muscles is shown by the arrow?

a. extensor carpi radialis

b. extensor carpi ulnaris

c. flexor carpi radialis

d. flexor carpi ulnaris

e. extensor digitorum

5. Which of the following usually causes the stretch reflex to be weak or absent?

a. upper motor neuron disorder
b. damage to the reflex arc
c. Parkinson's disease
d. clonus
e. hypertonia