Quiz Section Test 4-AA
Answers are given in red.

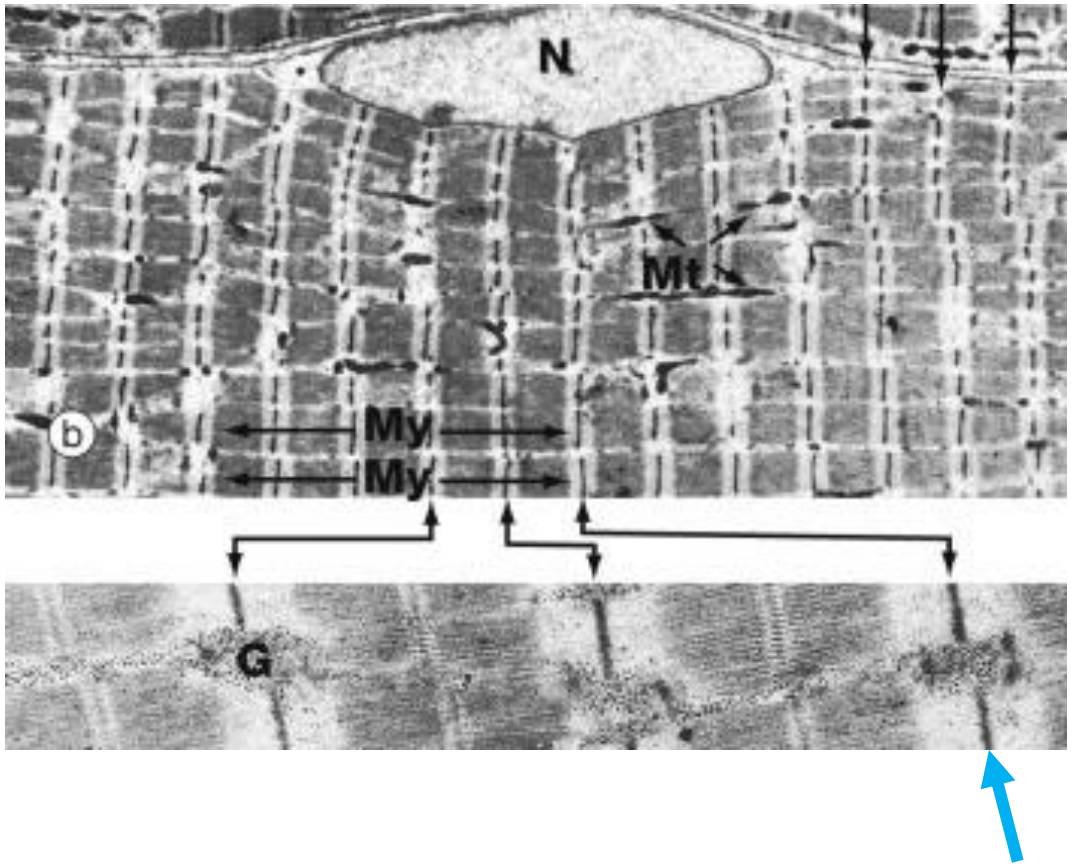

1. Which of the following is indicated by the arrow?

a. A-band

b. T-tubule

c. Z-disc

d. striation

e. myofibril

posterolateral view

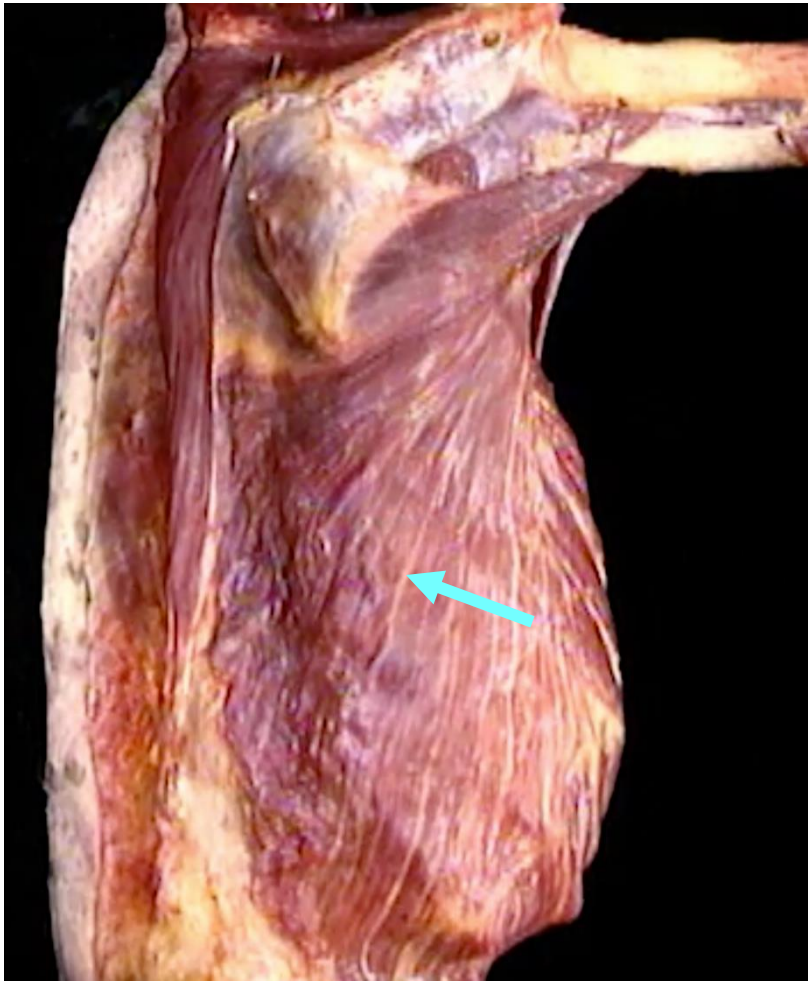

2. Name the muscle indicated by the arrow.

latissimus dorsi

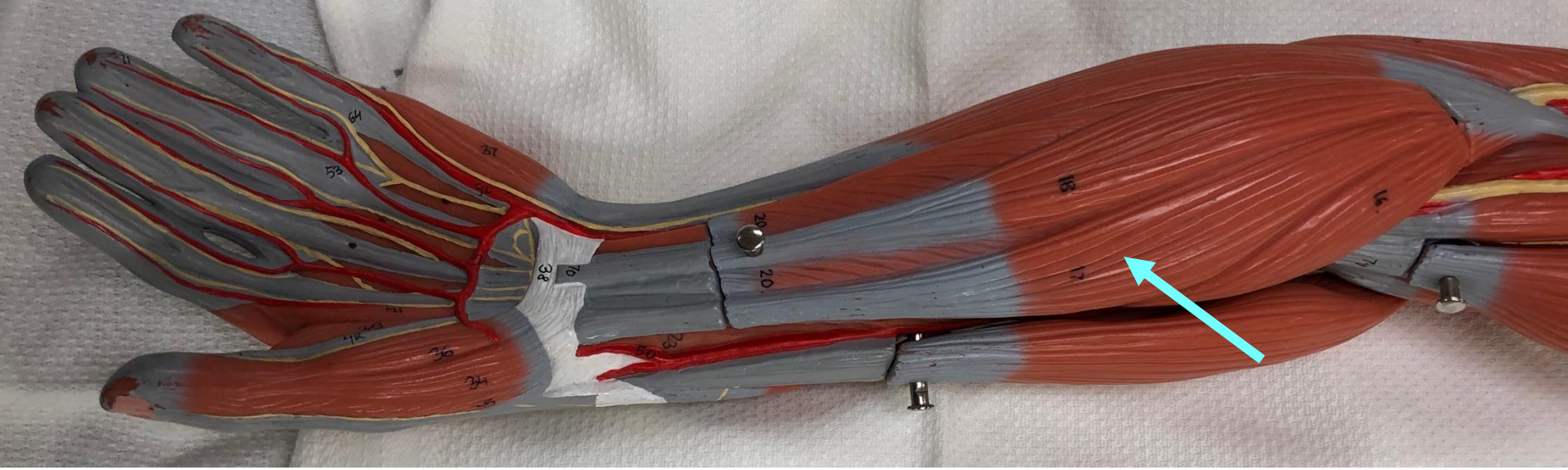

3. What is the action of the muscle indicated by the arrow?

a. flexion of the wrist

b. pronation of the forearm

c. extension of the wrist

d. extension of the forearm

e. flexion of the forearm

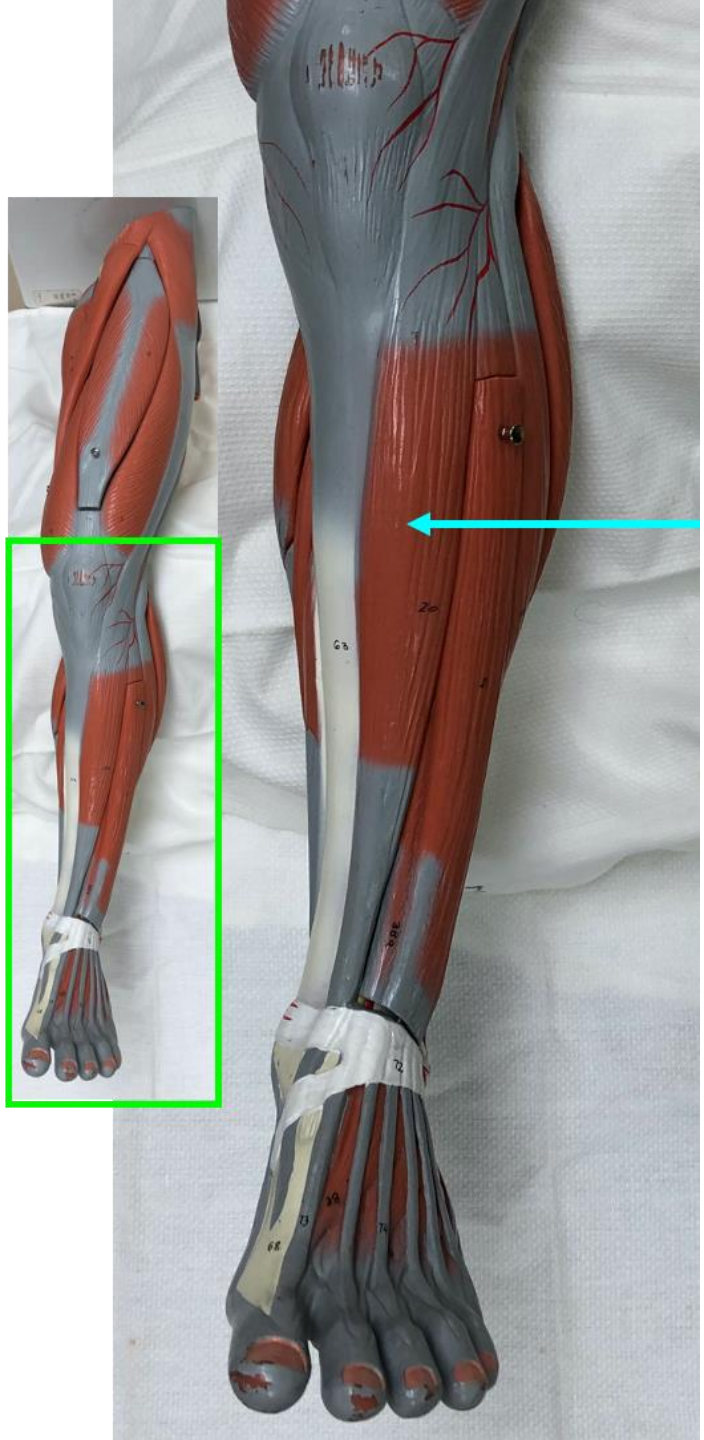

4. Name the muscle indicated by the arrow.

tibialis anterior

5. Which of the following usually causes the stretch reflex to be weak or absent?

a. upper motor neuron disorder
b. damage to the reflex arc
c. clonus
d. use of a muscarinic antagonist drug