Quiz Section Test 4-AC
Answers are given in red.

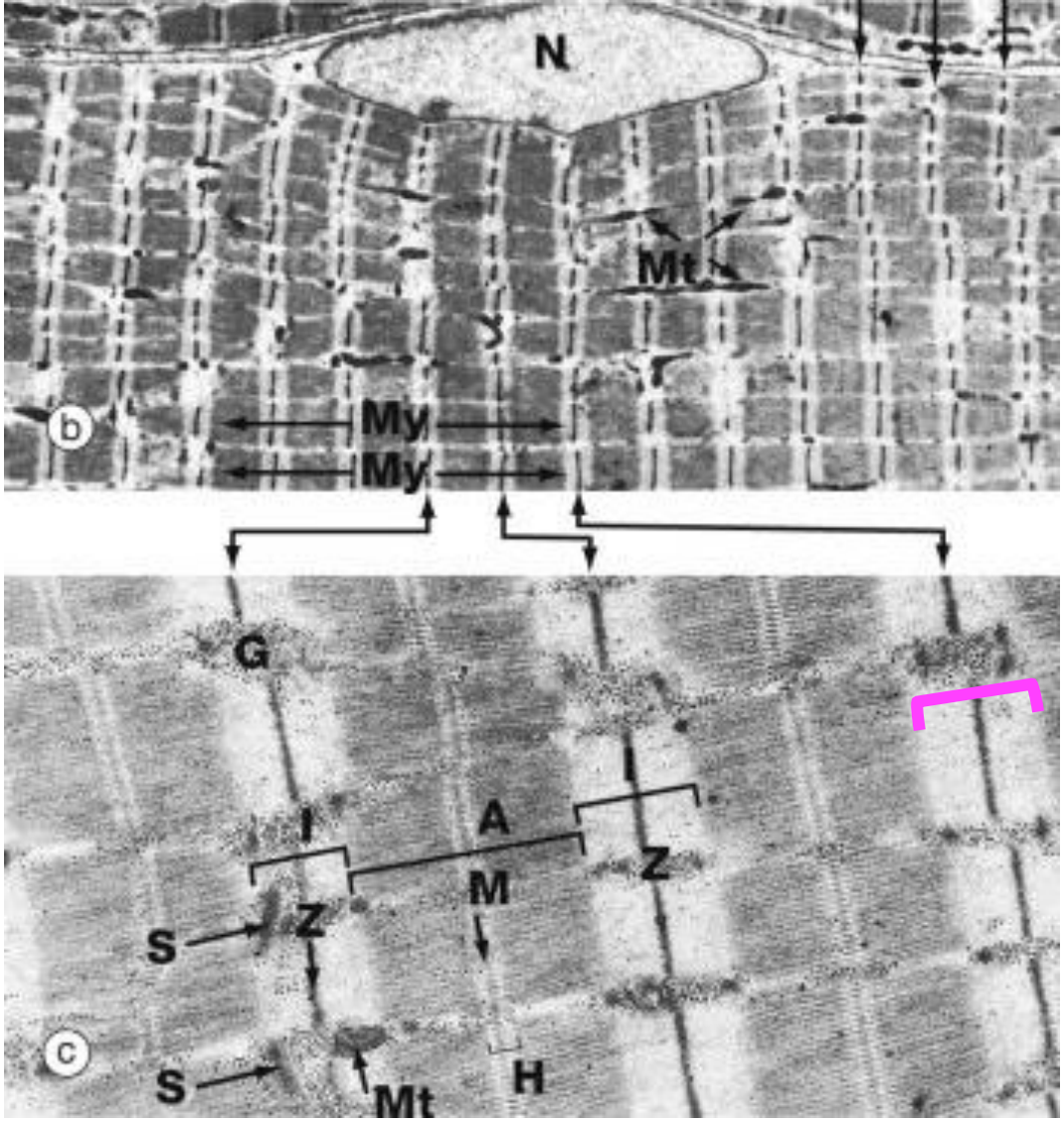

1. Name the region indicated by the pink bracket.

I-band

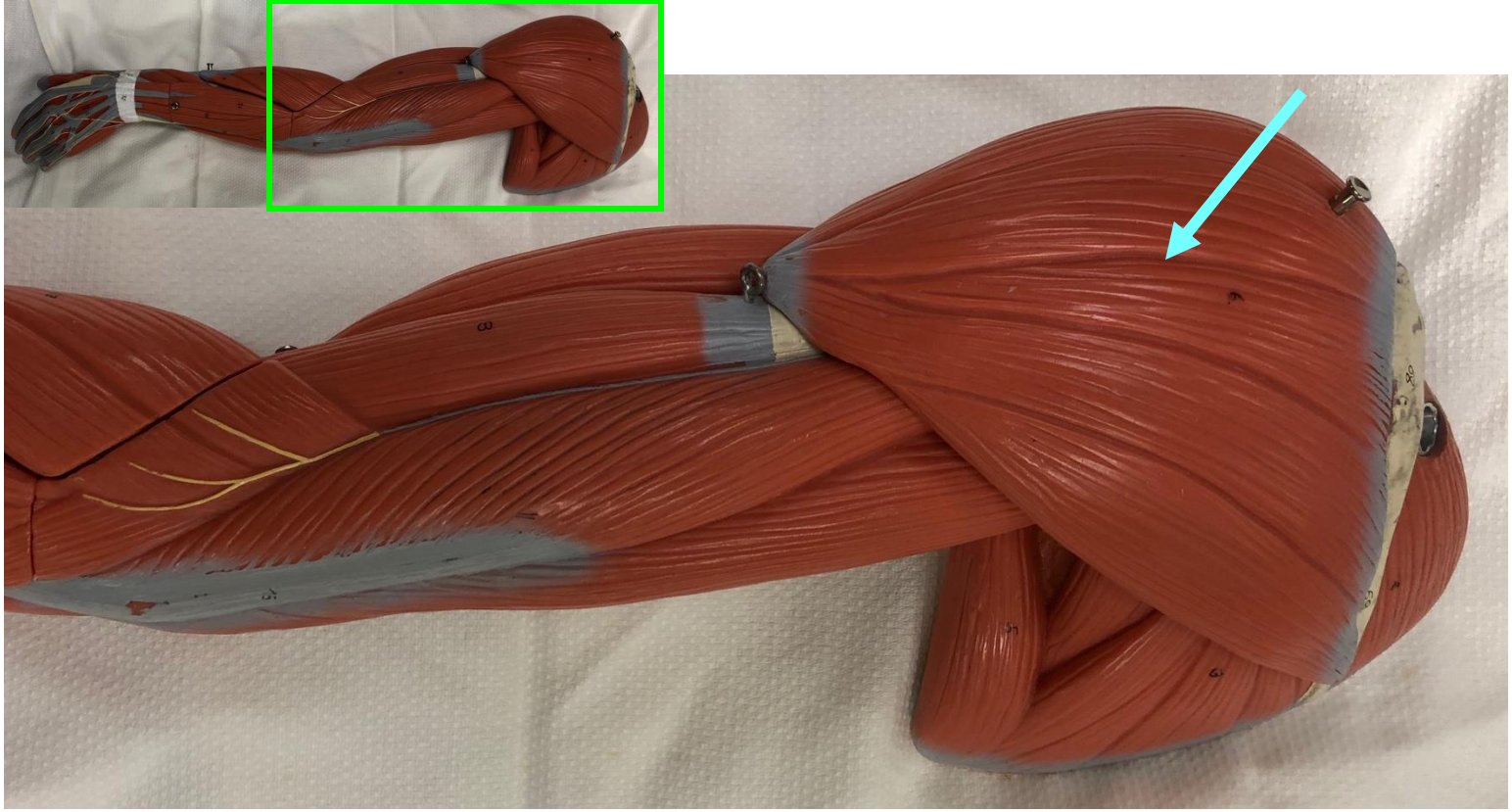

2. Name the muscle indicated by the arrow.

deltoid

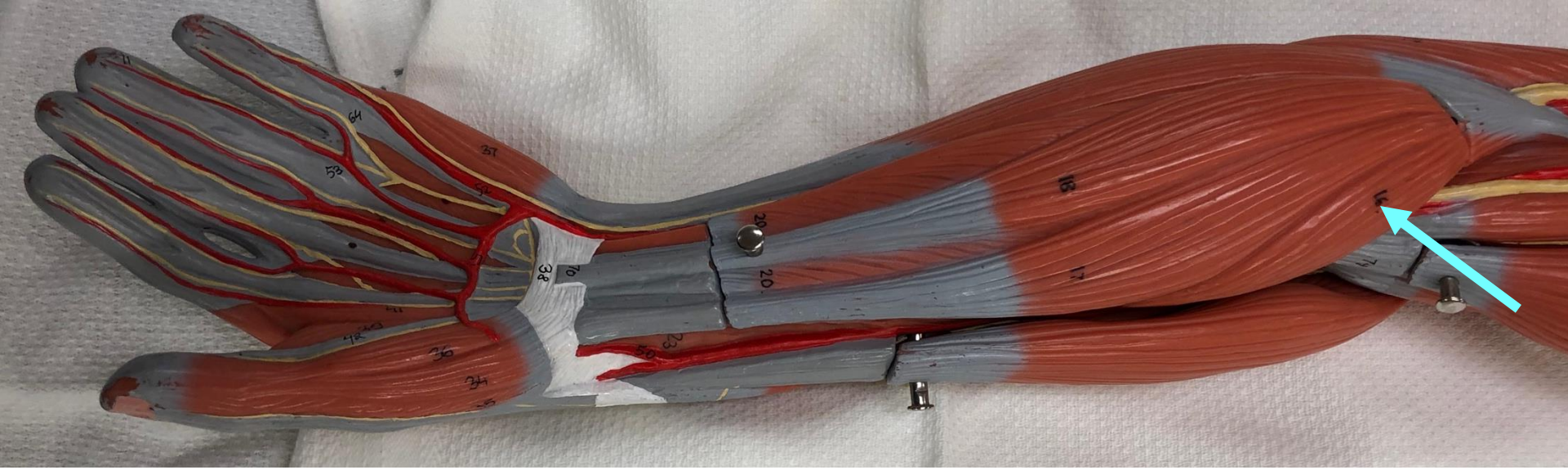

3. What is the action of the muscle indicated by the arrow?

a. pronation of the forearm
b. extension of the wrist
c. flexion of the wrist
d. extension of the forearm
e. supination of the forearm

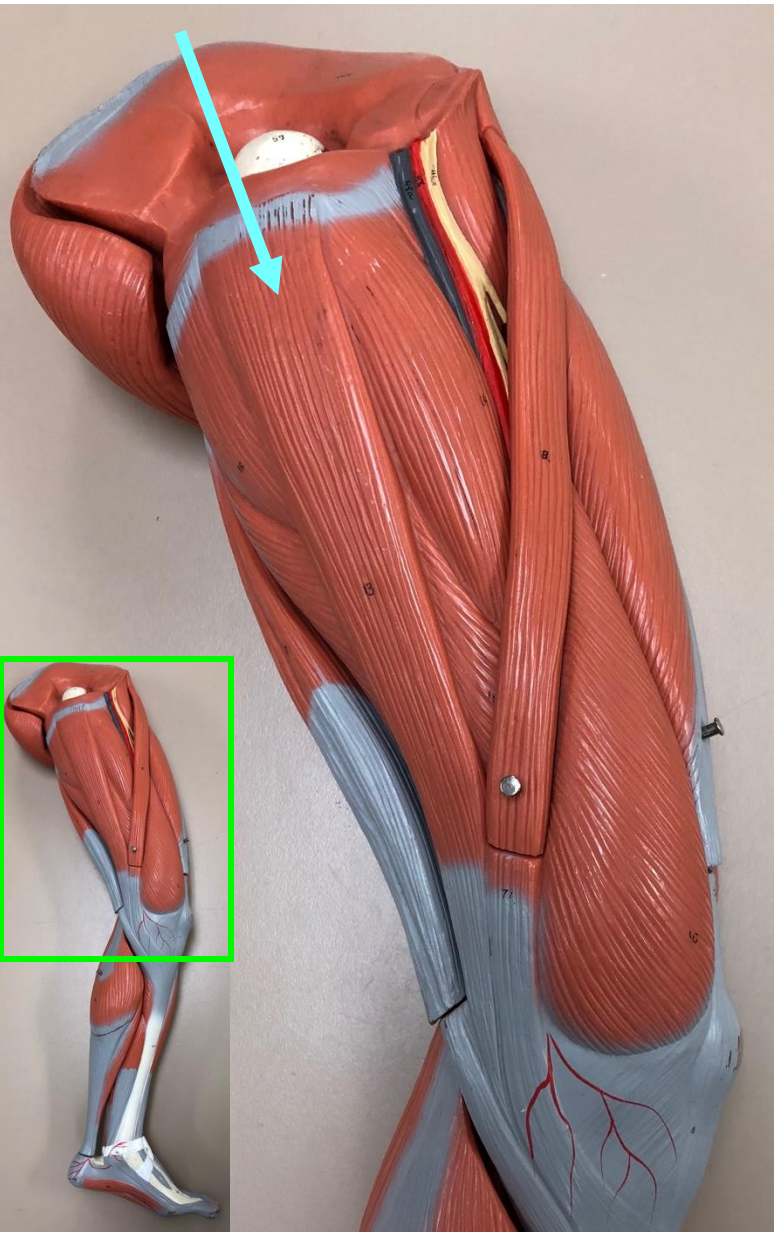

4. Which of the following muscles is indicated by the arrow?

a. sartorius
b. adductor longus
c. vastus medialis
d. gracilis
e. adductor magnus

5. When you strike the patellar tendon to elicit a stretch reflex, what sensor are you activating?

muscle spindle