Quiz Section Test 2-AA
Answers are given in red.

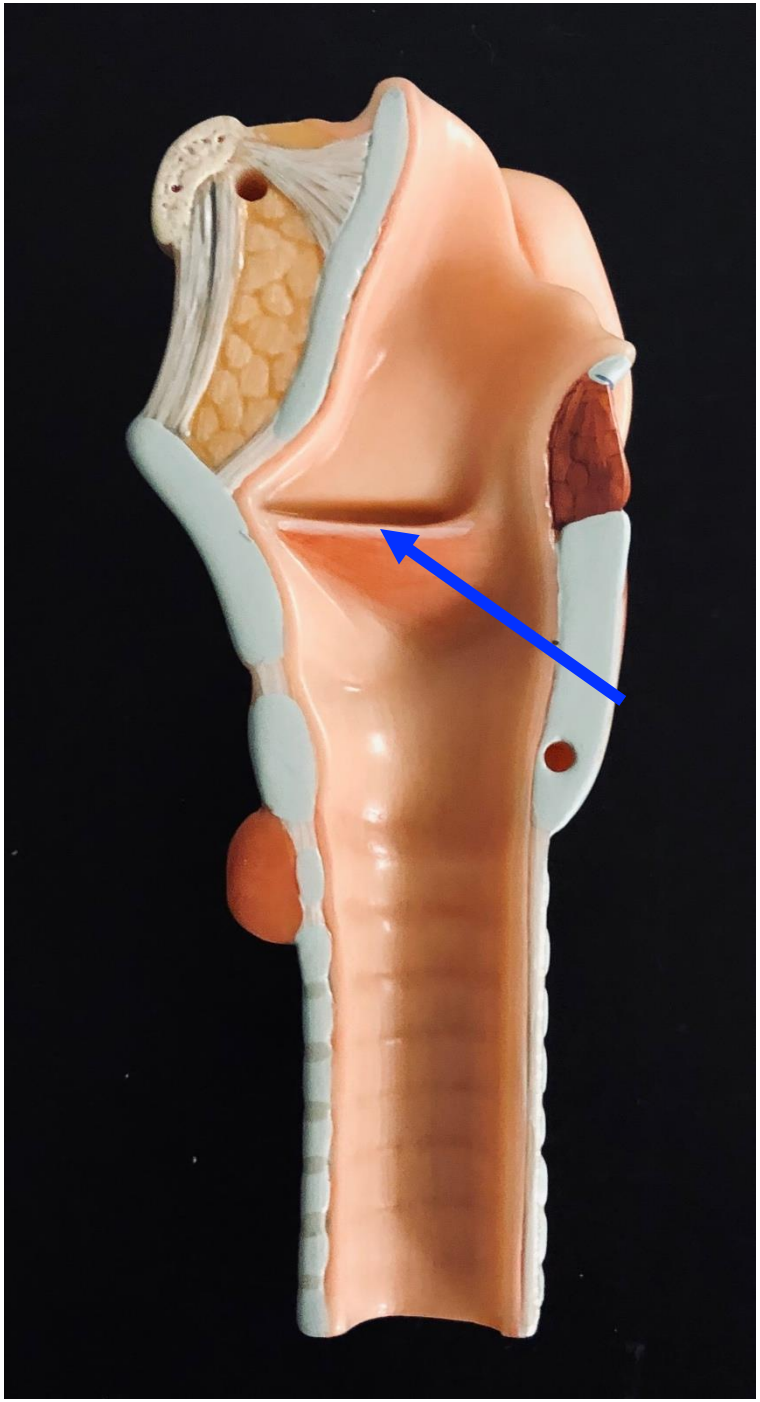

1. Name the structure indicated by the arrow.

vocal fold

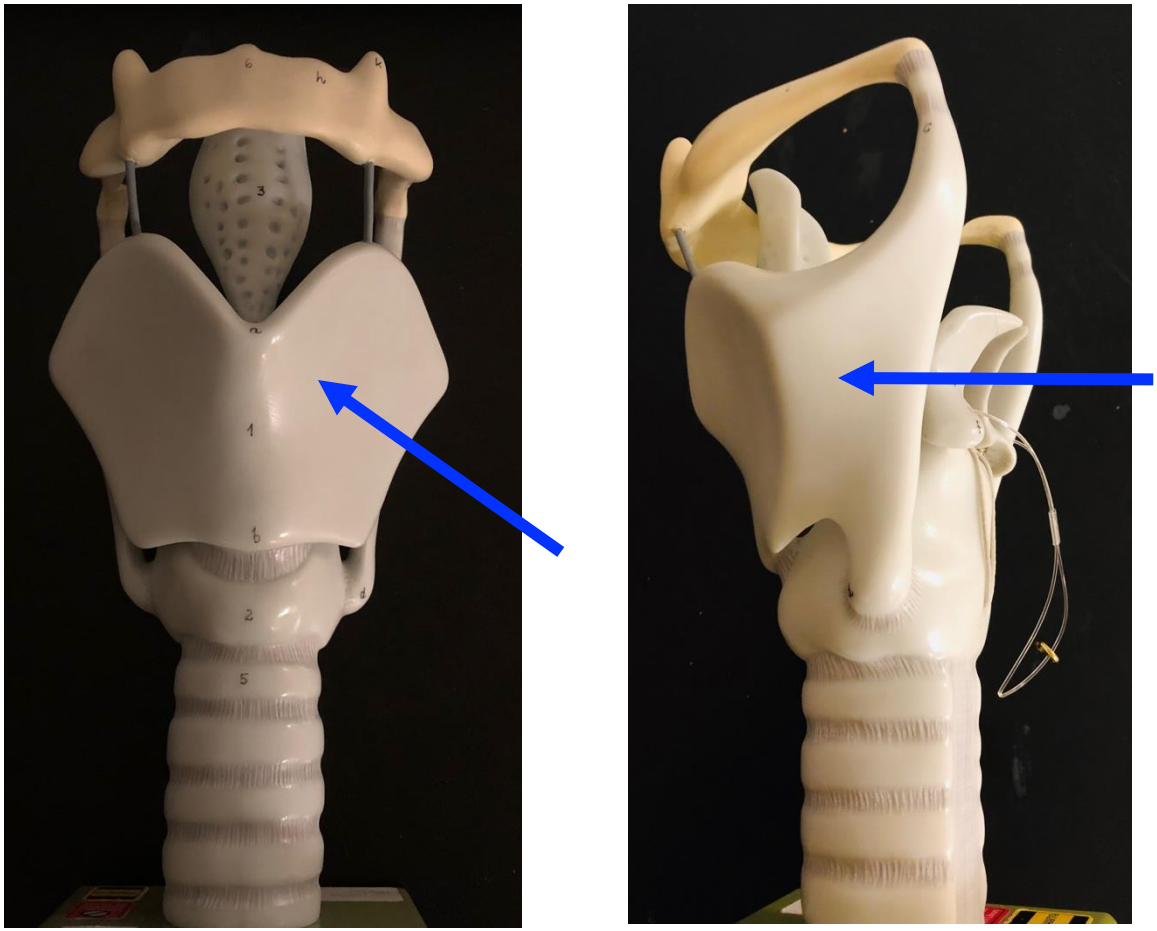

2. Which of the following is indicated by the arrow?

a. hyoid bone
b. arytenoid cartilage
c. cricoid cartilage
d. glottis
e. thyroid cartilage

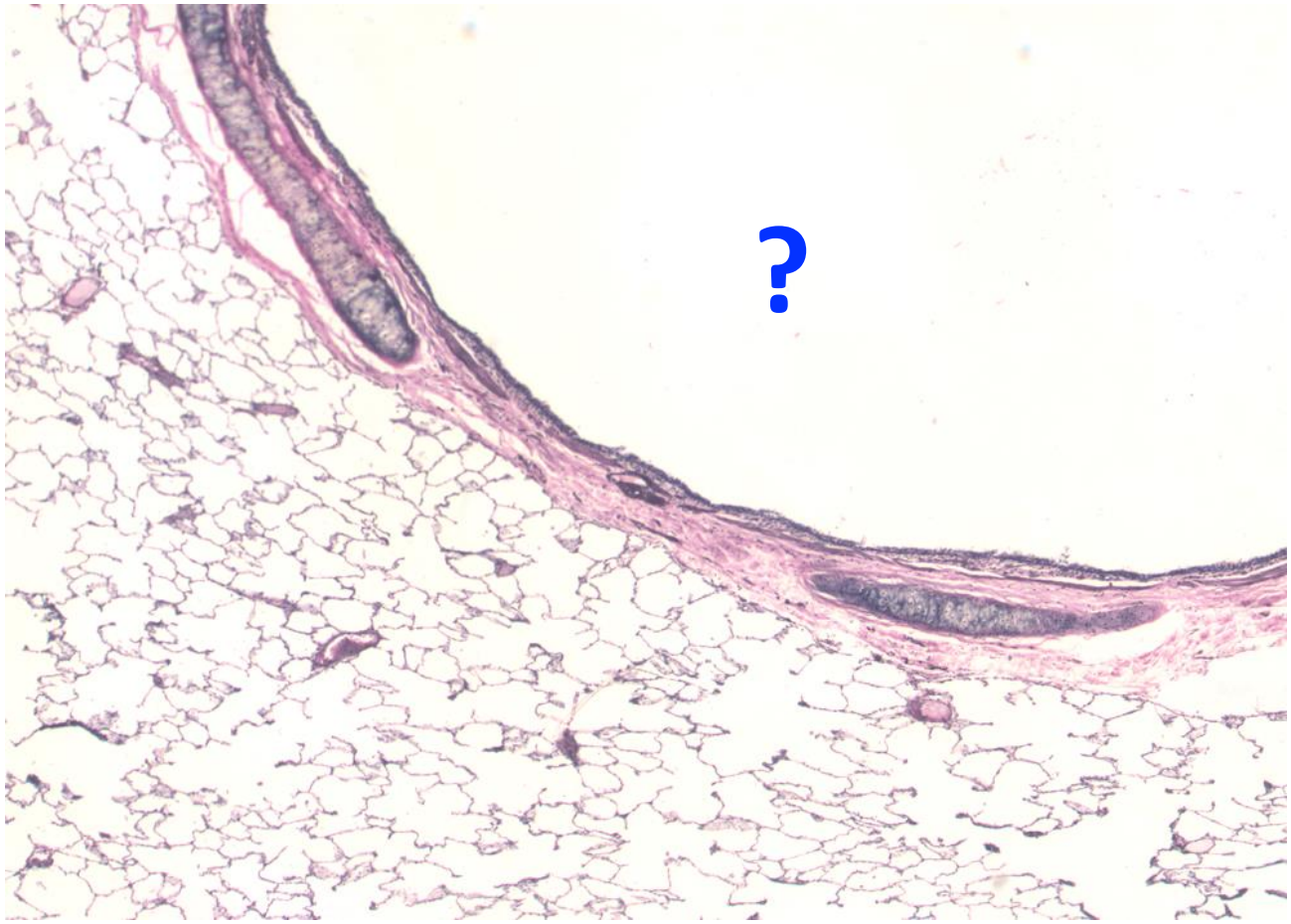

3. Which of the following is indicated by the question mark?

a. alveolus
b. alveolar duct
c. bronchus
d. trachea
e. bronchiole

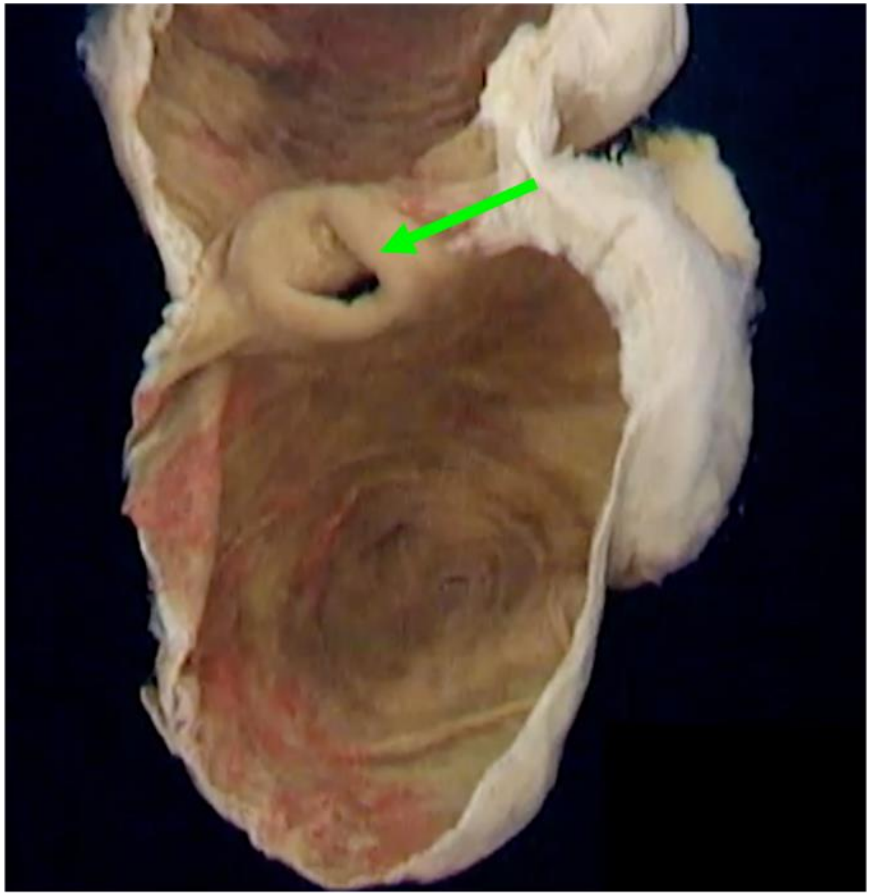

internal view of isolated cecum

4. Name the structure indicated by the green arrow.

ileocecal valve

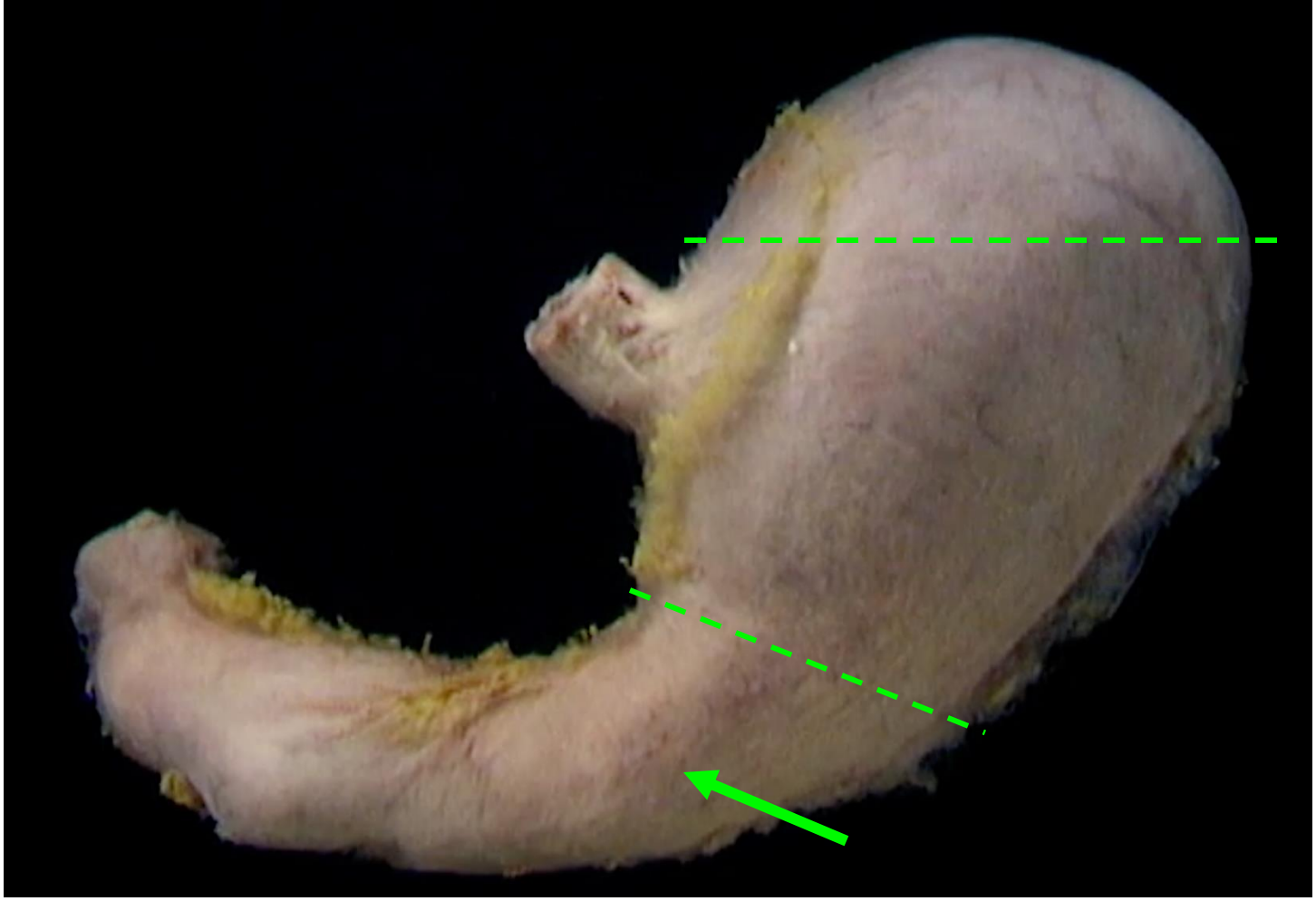

5. What region is indicated by the arrow?

a. antrum

b. body

c. fundus

d. pylorus

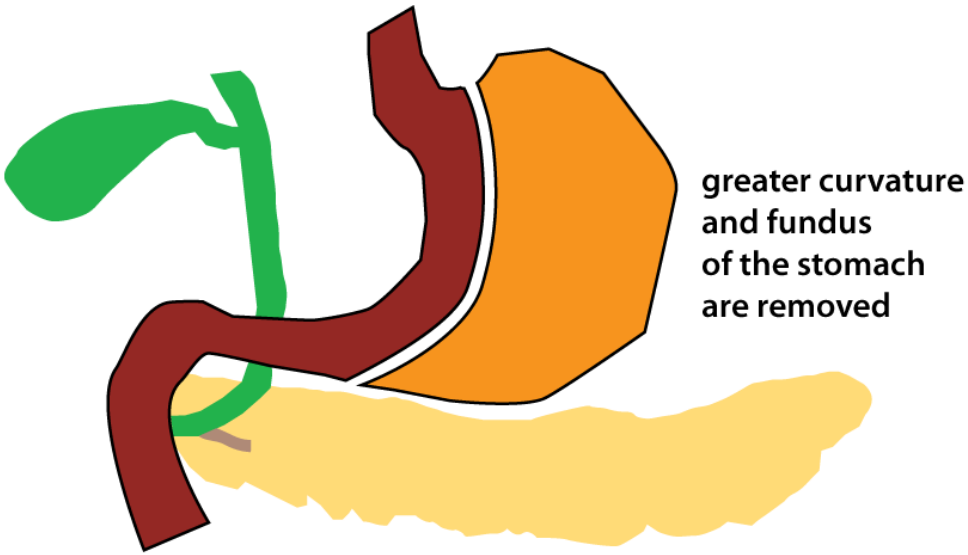

6. Fill in the blank. Decreased secretion of _____ occurs after sleeve gastrectomy, and may contribute to weight loss.

a. GLP-1
b. insulin
c. mucus
d. ghrelin
e. PYY

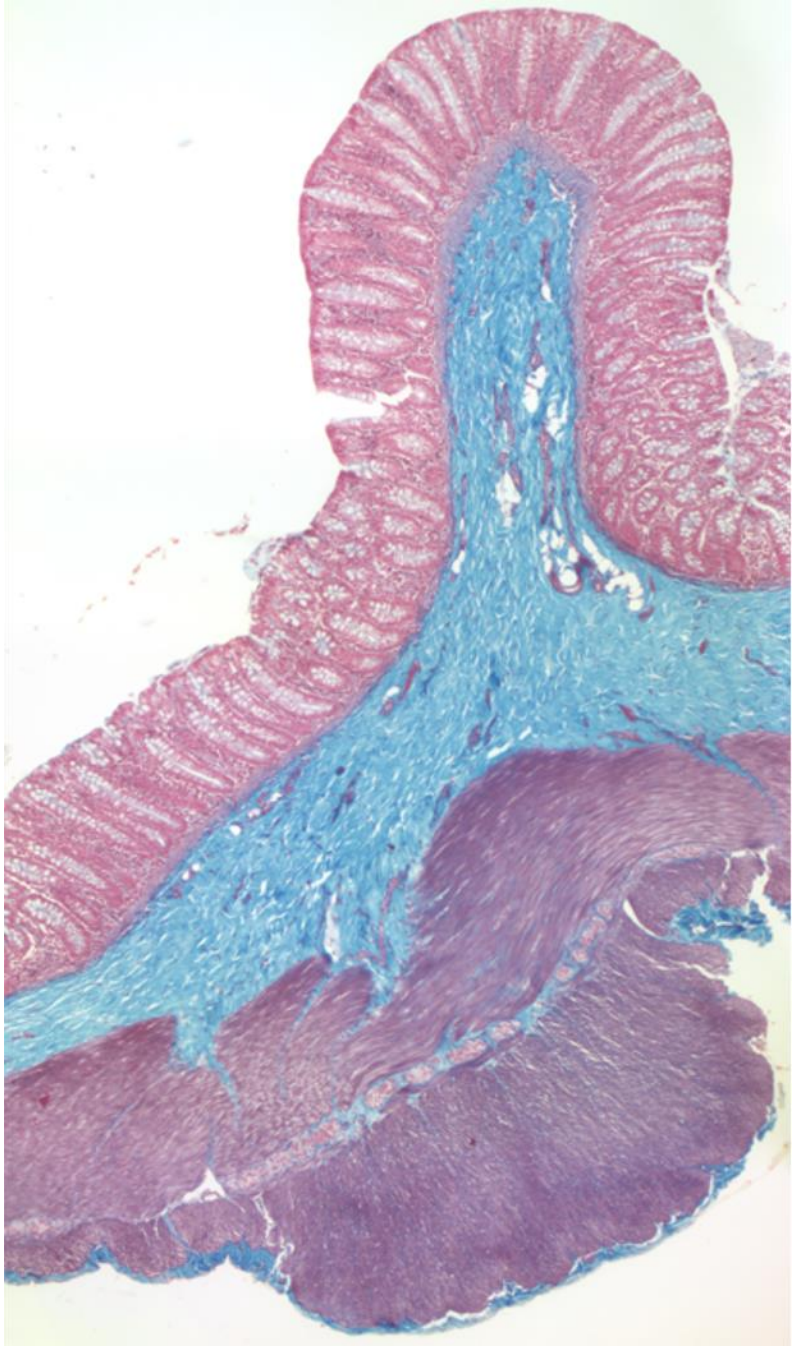

7.

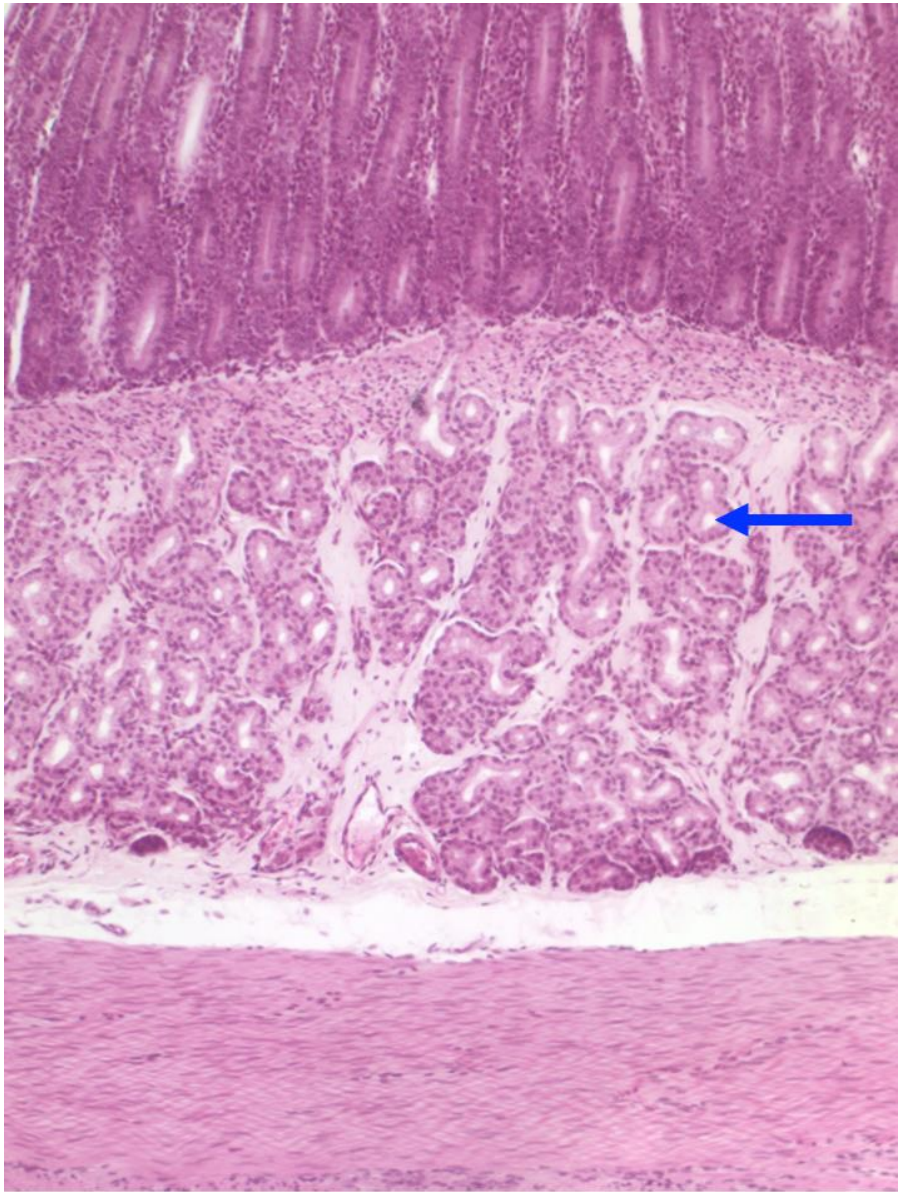

Which of the following organs is shown?

a. esophagus
b. stomach
c. duodenum
d. jejuno-ileum
e. large intestine

8.

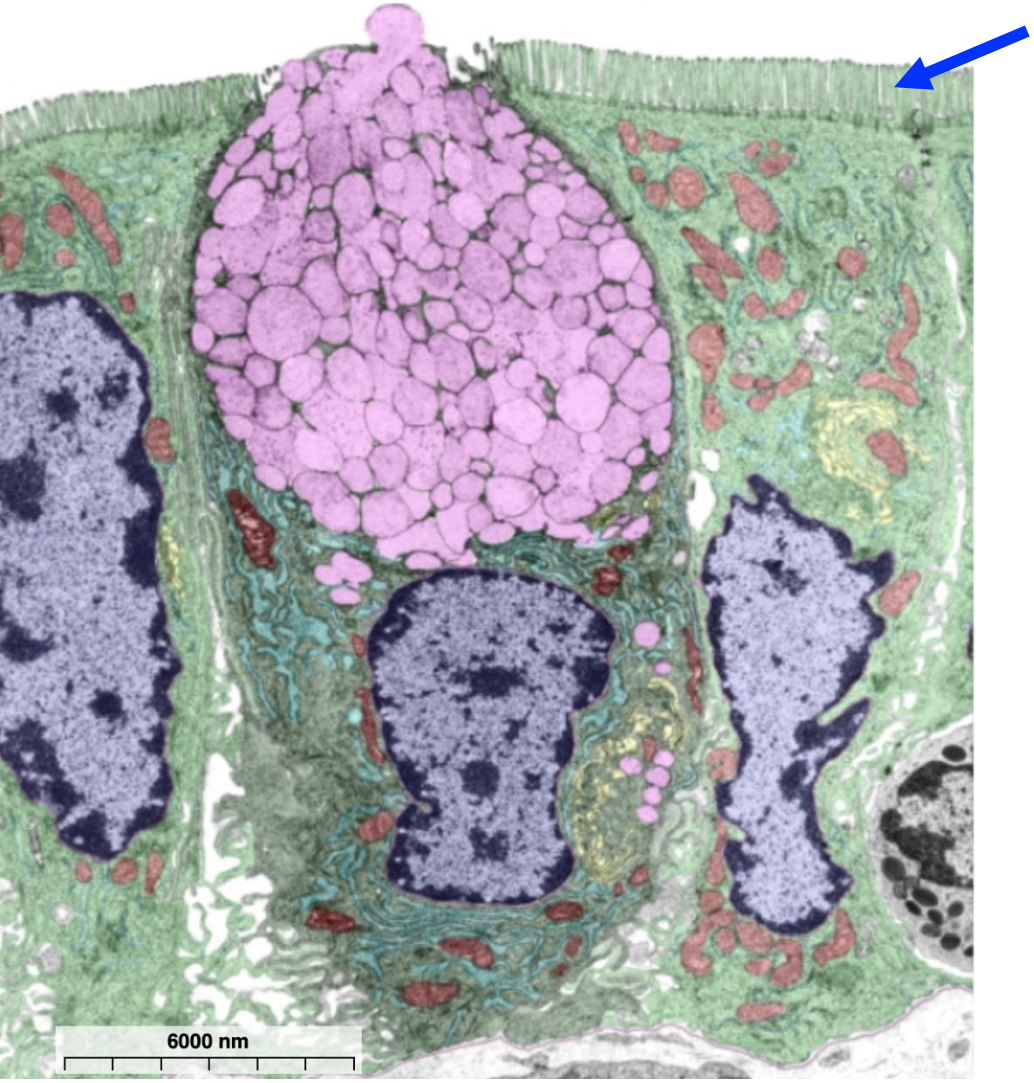

Name the structure indicated by the arrow.

Brunner's gland

9. Name the structures indicated by the blue arrow.

microvilli

A biopsy taken during her endoscopy showed **villous shortening** and an increased number of **intraepithelial lymphocytes**, consistent with **celiac disease**.

A Ms J's duodenal biopsy specimen

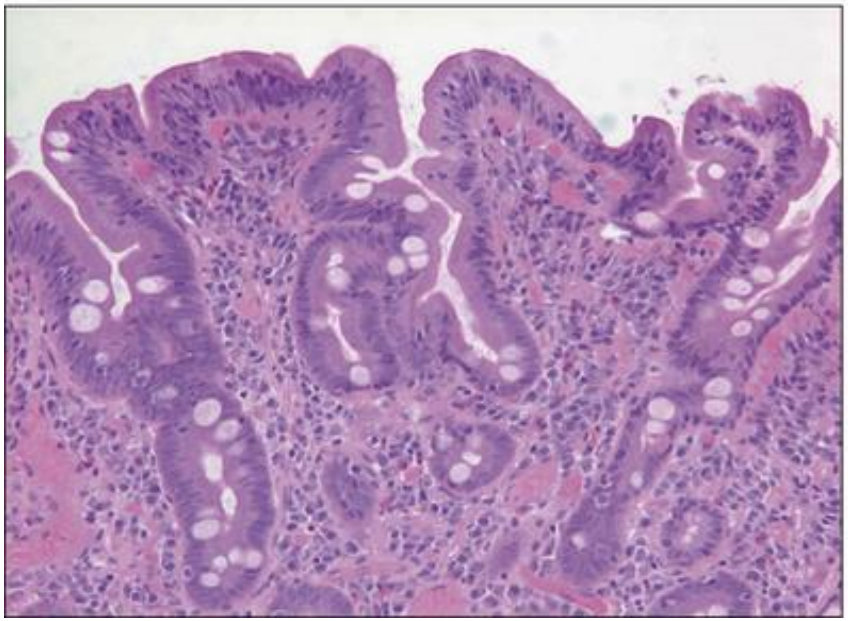

B Example of normal duodenal biopsy specimen

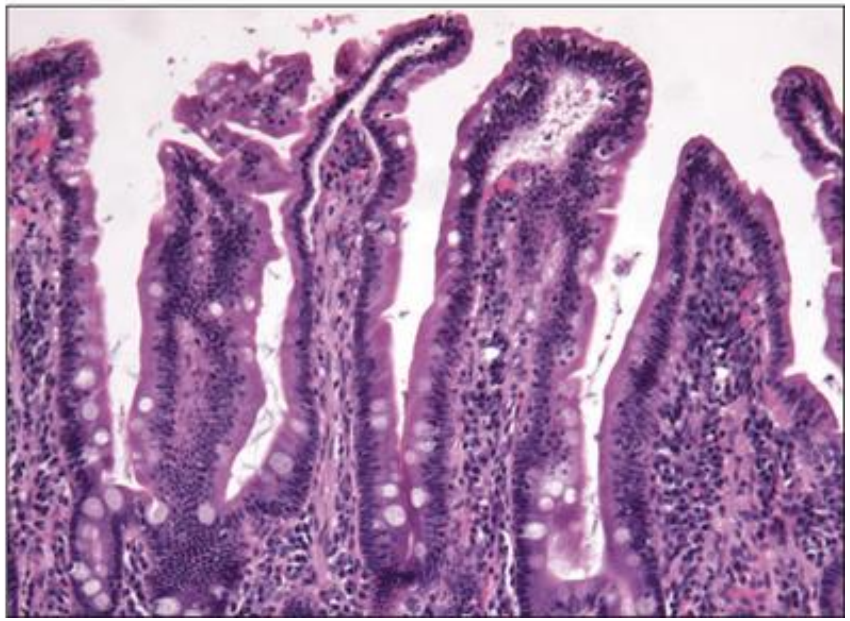

10. What was the other finding in this patient, consistent with the tissue damage that occurs in celiac disease?

a. anemia
b. increased hematocrit
c. esophageal inflammation
d. gastric ulcer